Task 1 - Perceptron: point on the line

Consider a line given by the following equation:

$$y = 3x + 2$$

Task

Generate the set of 100 points and use a perceptron to find out whether the points lie above, below, or on the line.

Instructions

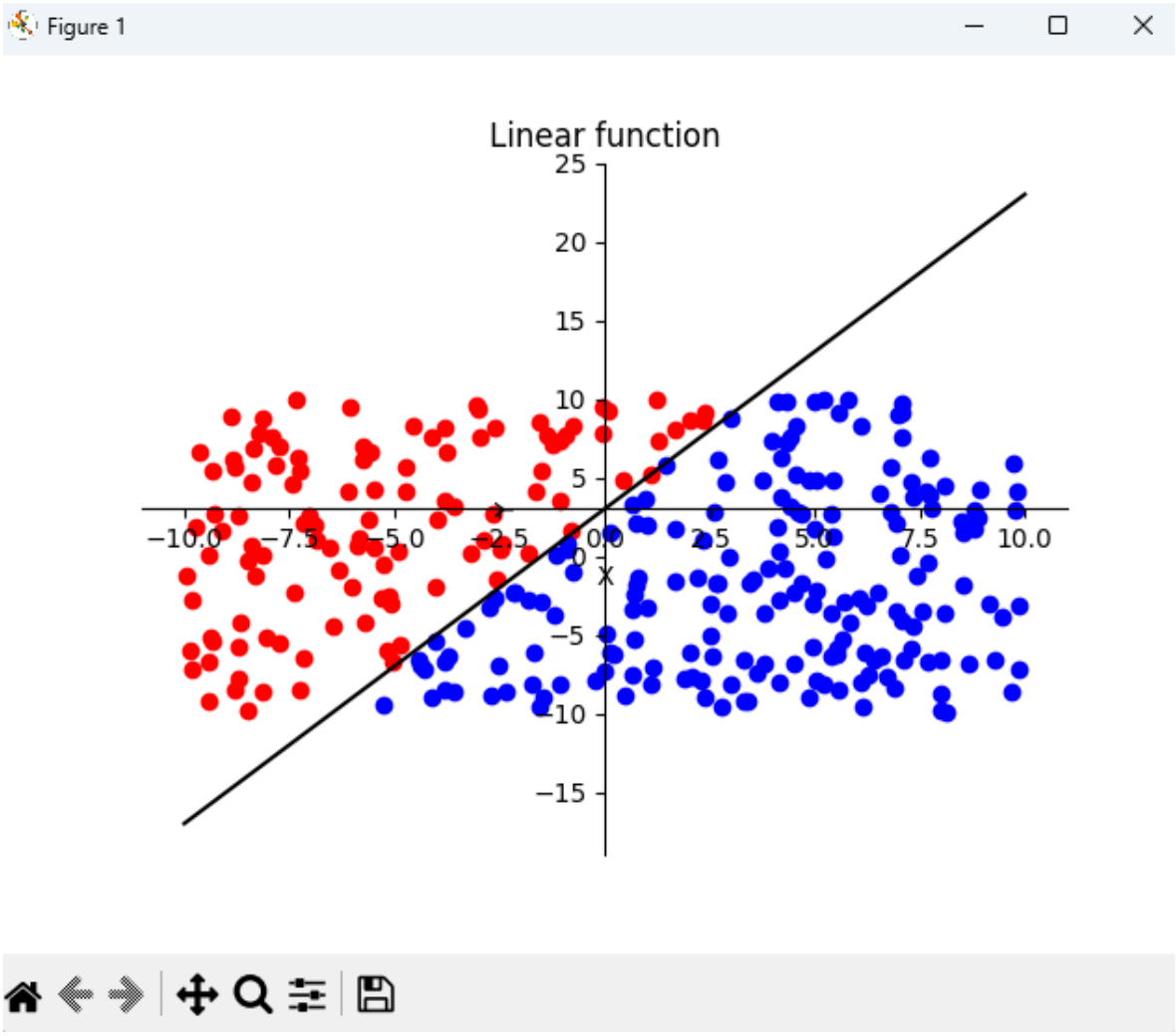

Visualize the line and the points (use different colors for points lying above, below, and on the line).

Example 1

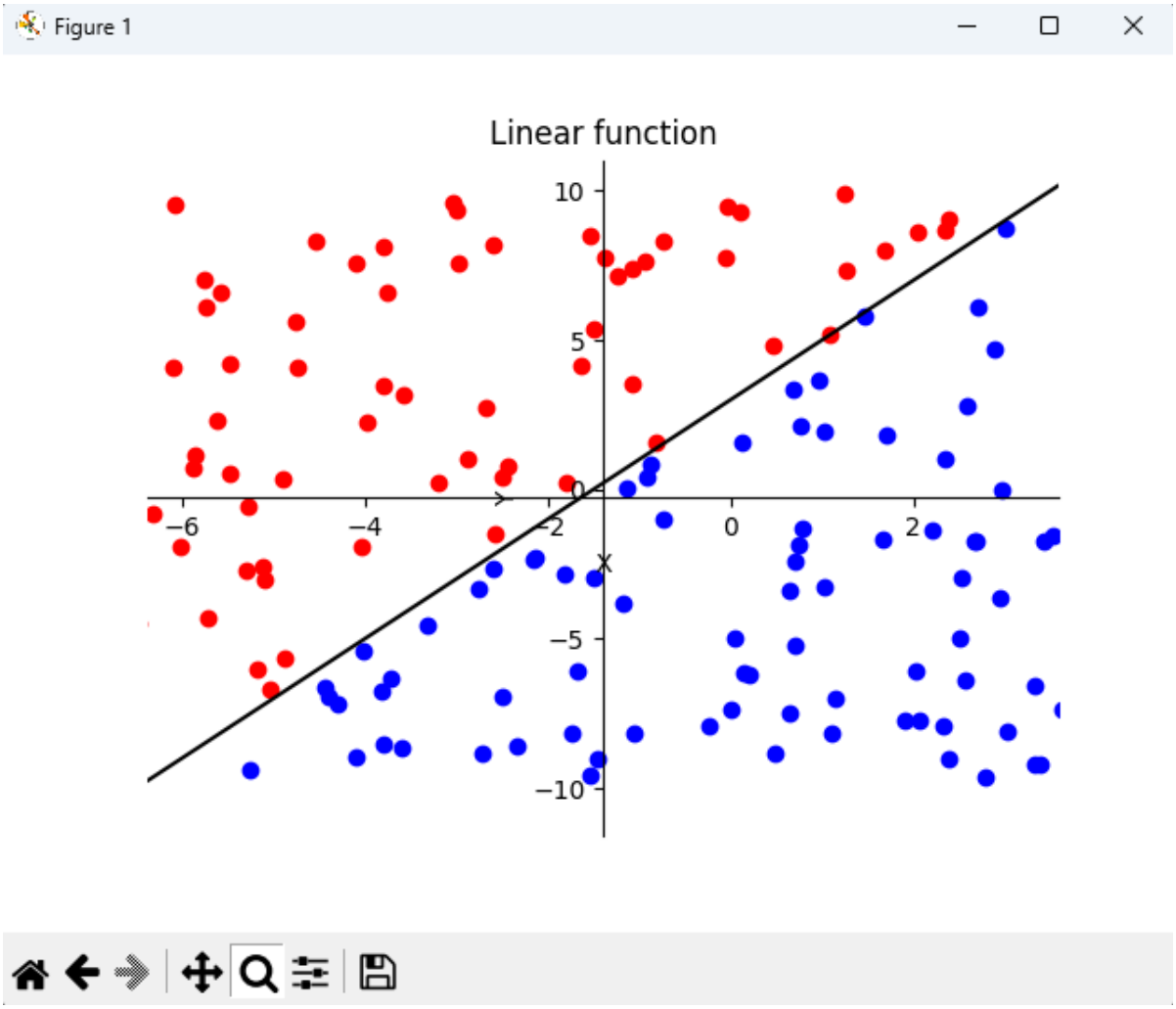

Example 2